4-group Math™ by Kuske Math™

Fun Pages

Step #6, Part 2: Recognize the 4-group Number Pattern for 5, 6, 7

Created by
Lynn Kuske, M.Ed.

Name

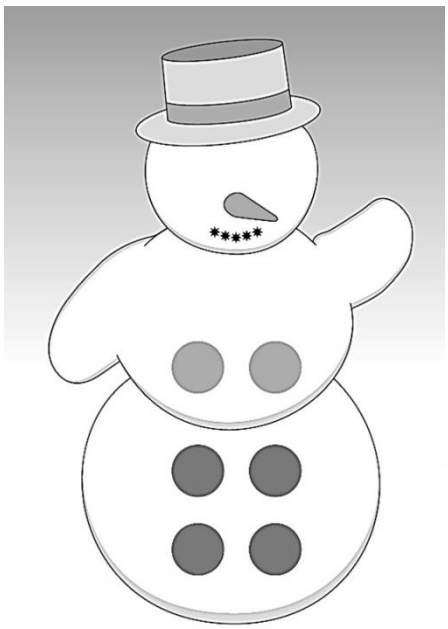

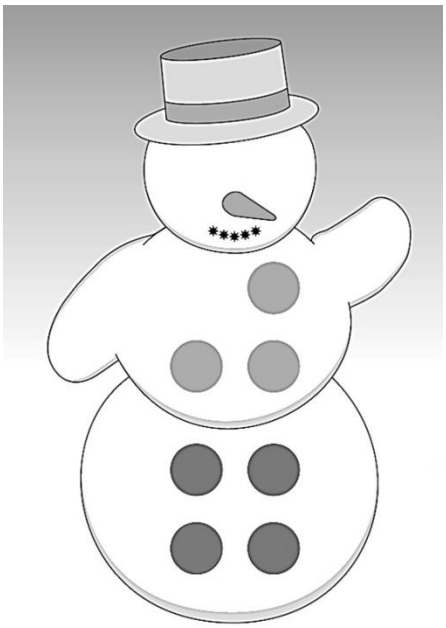

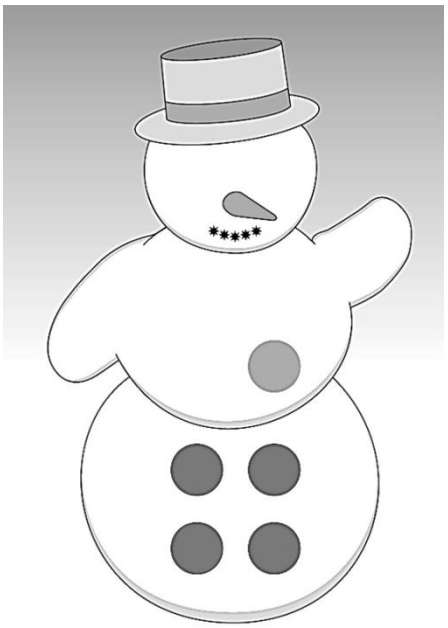

Draw a line from Ten-man to the number he shows.
Use your "math eyes." Can you match without counting?

5 6 7

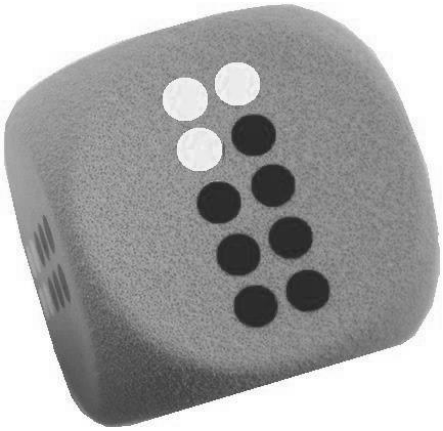

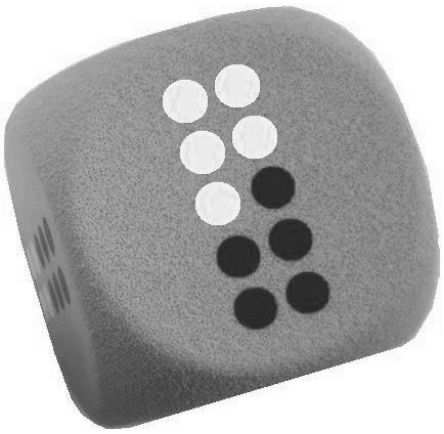

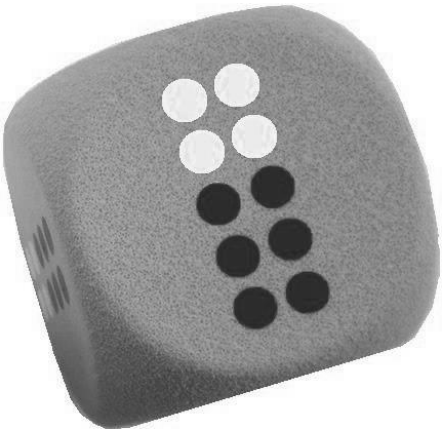

Draw lines from the dice to the matching number shown with the <u>black</u> dots.
Use your "math eyes." Can you match without counting?

5 6 7

Copyright © 2016 Kuske Math, Inc.

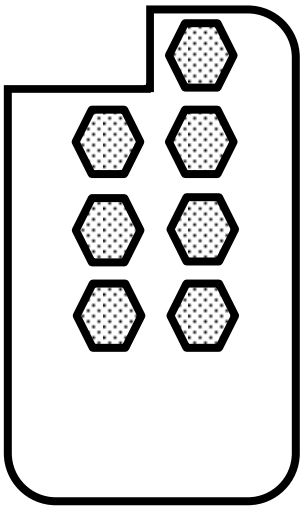

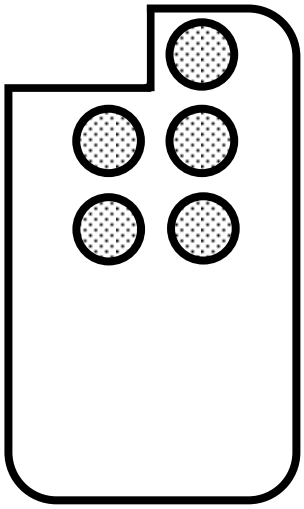

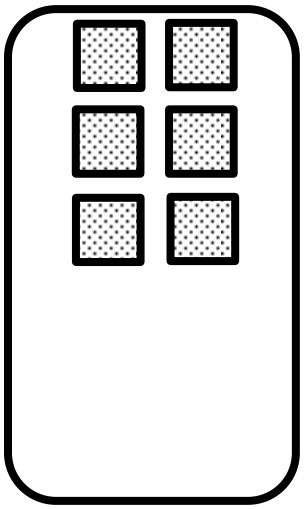

Which cards go together? Draw lines from the number pattern cards to their matching number cards. Use your "math eyes." Can you match without counting?

5

6

7

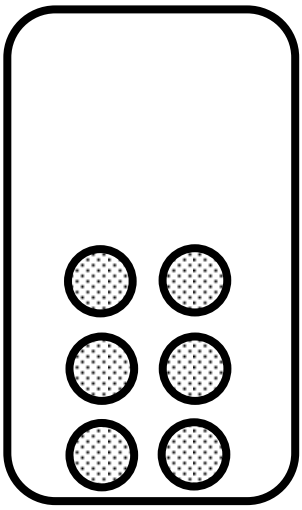

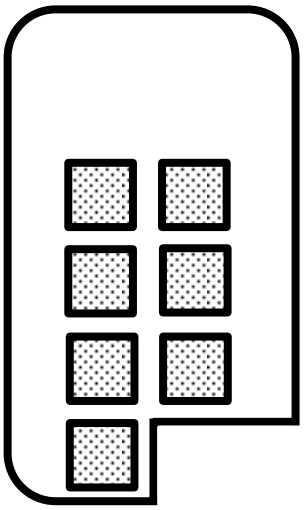

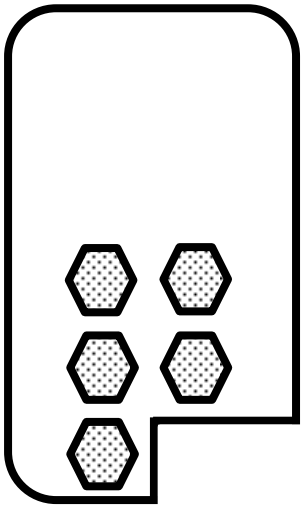

Copyright © 2016 Kuske Math, Inc.

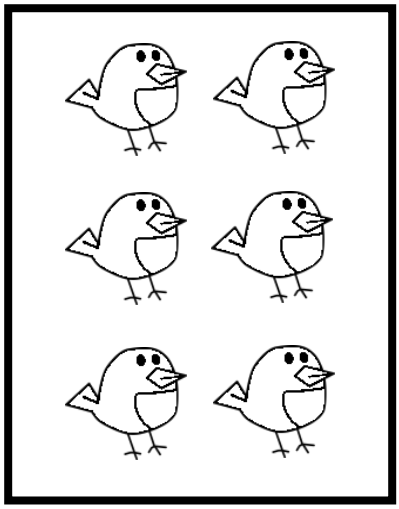

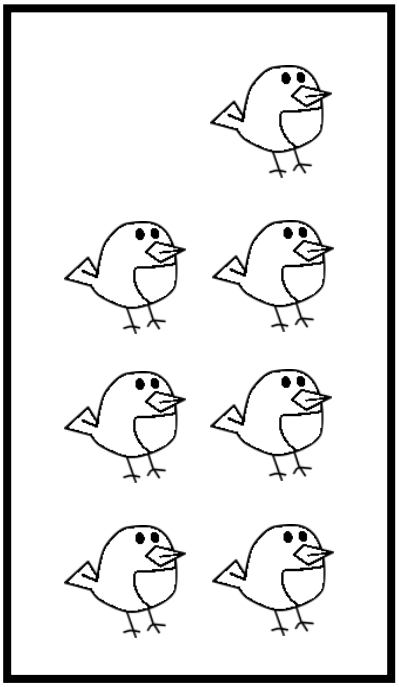

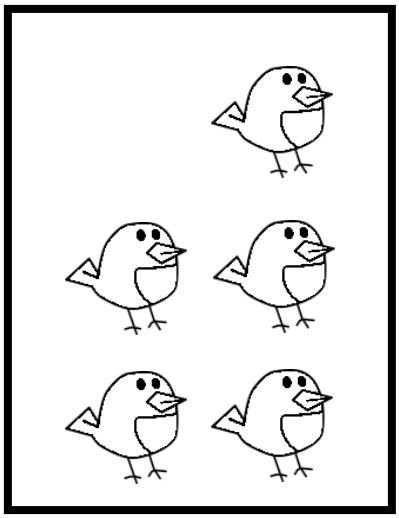

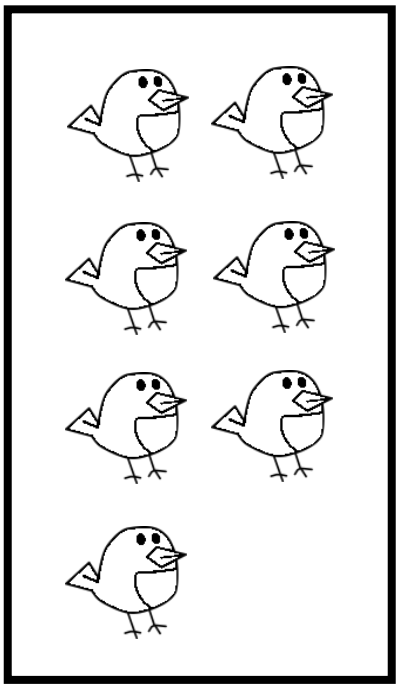

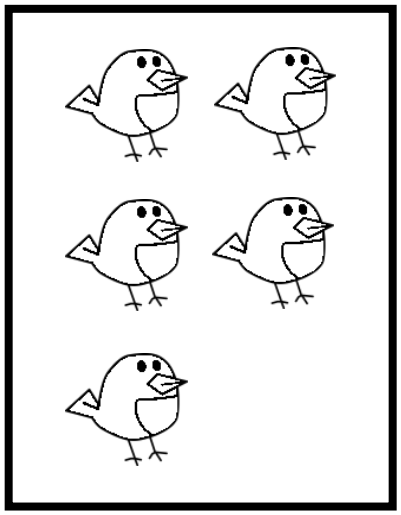

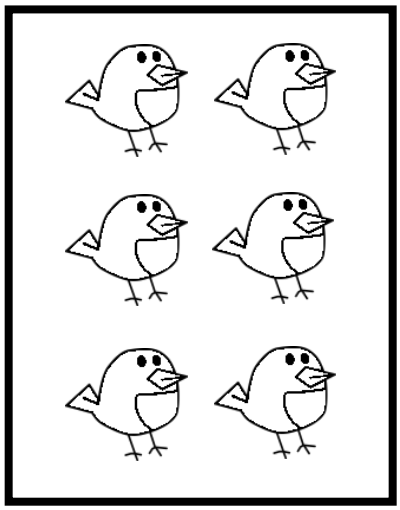

Draw lines from the numbers to the matching number pattern picture.
Use your "math eyes." Can you match without counting?

5

6

7

Copyright © 2016 Kuske Math, Inc.

Match the pictures to the numbers. Use your "math eyes." Can you match without counting?

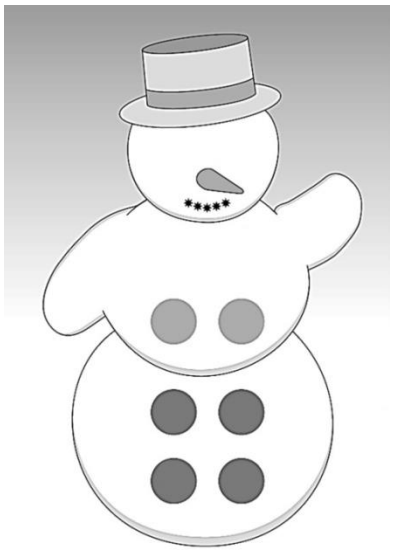

5

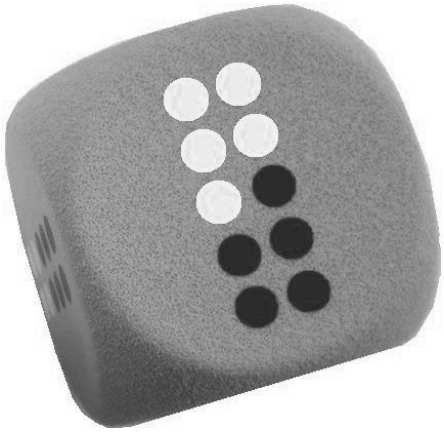

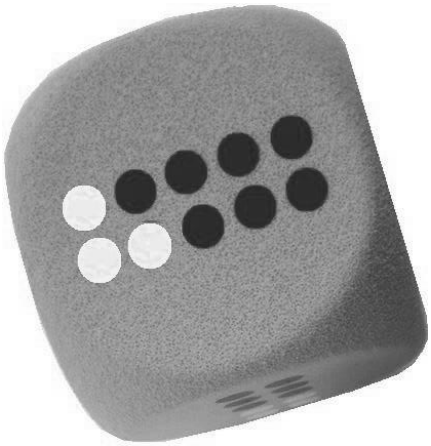

6

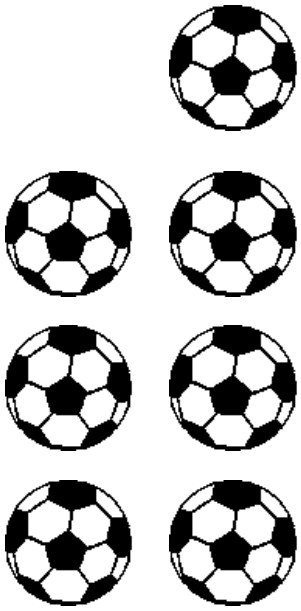

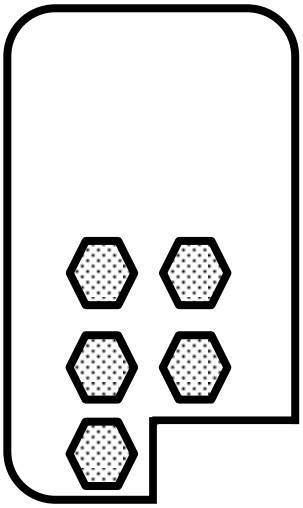

7

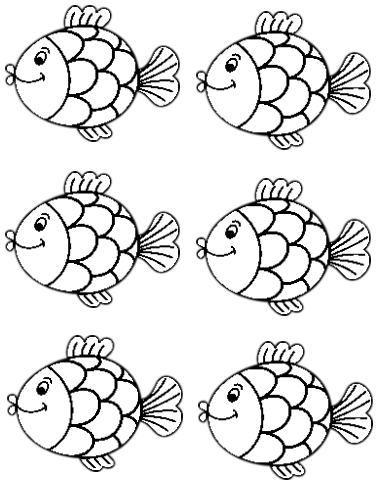

Copyright © 2016 Kuske Math, Inc.

How many do you see? Circle the number. Use your "math eyes." Do you know without counting?

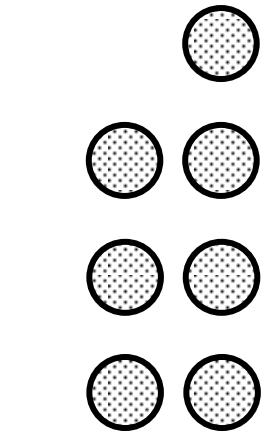

5 6 7

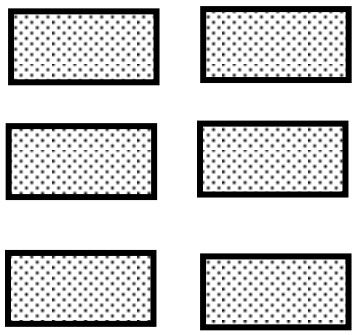

5 6 7

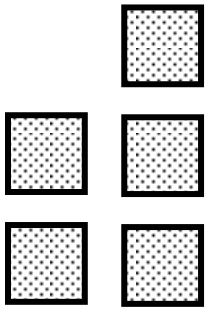

5 6 7

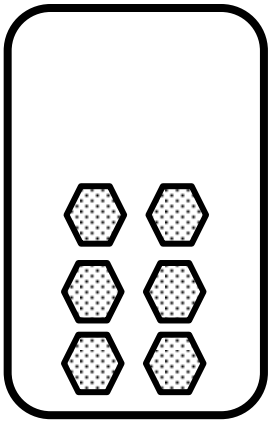

5 6 7

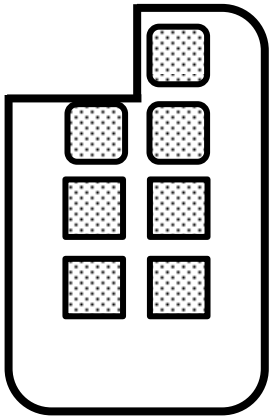

5 6 7

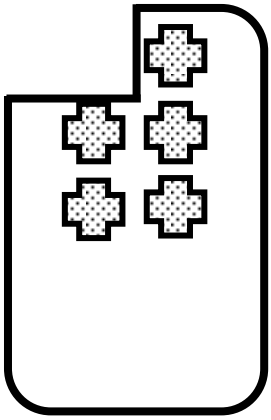

5 6 7

Copyright © 2016 Kuske Math, Inc.

Color the picture that shows the number. Use your "math eyes." Do you know without counting?

5	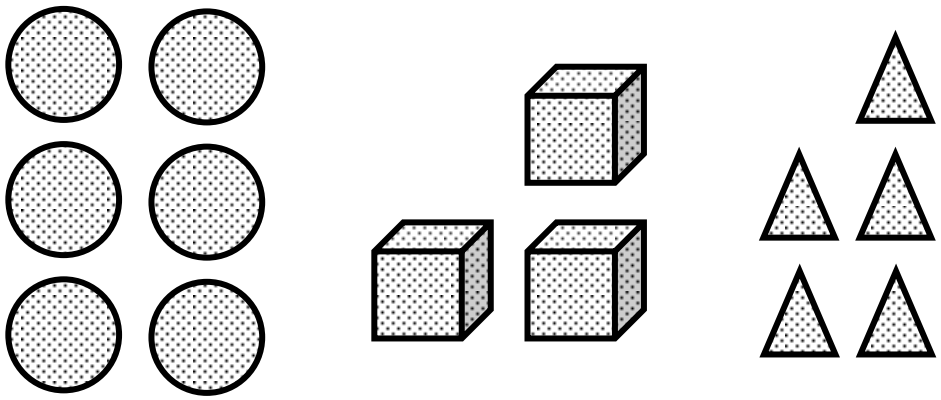
6	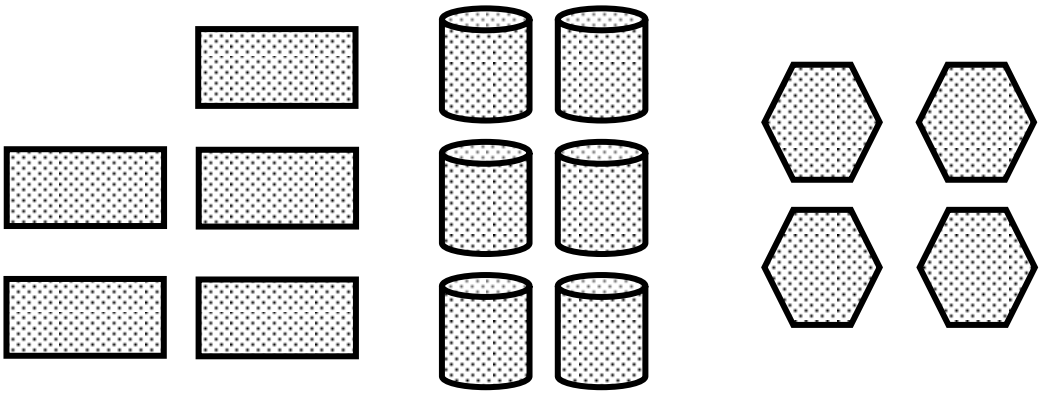
7	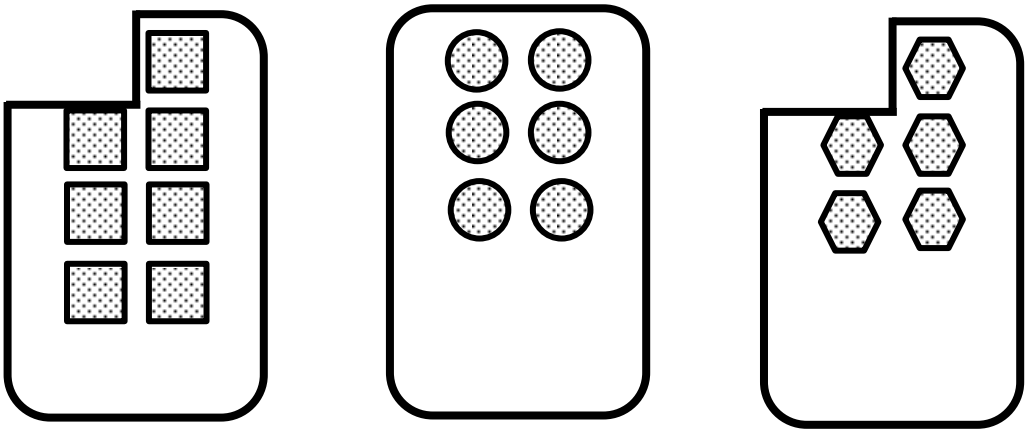

Copyright © 2016 Kuske Math, Inc.

Circle the number that will fit in the white space. Use your "math eyes." Do you know without counting?

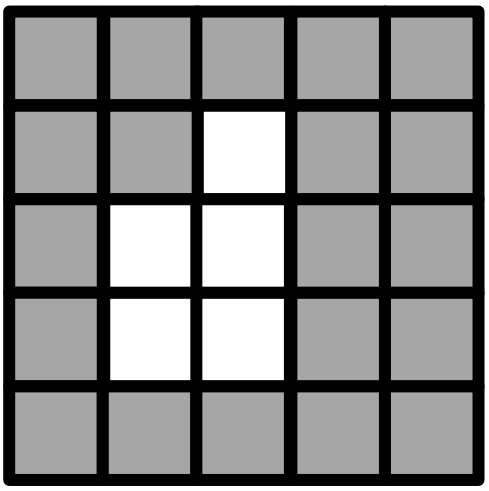

5 6 7

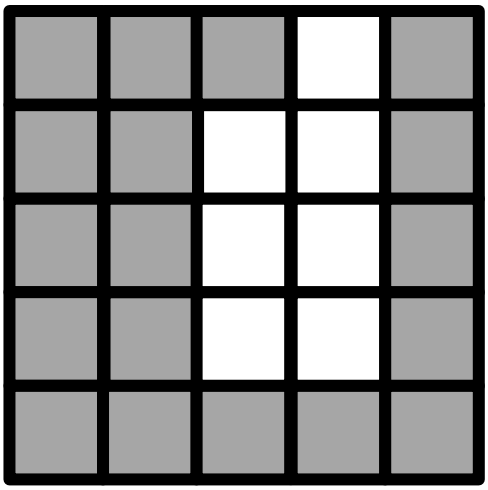

5 6 7

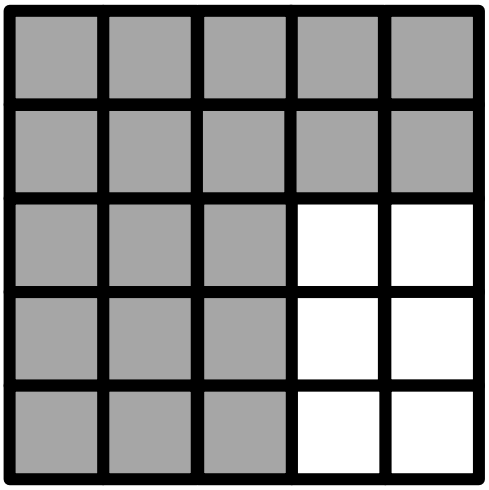

5 6 7

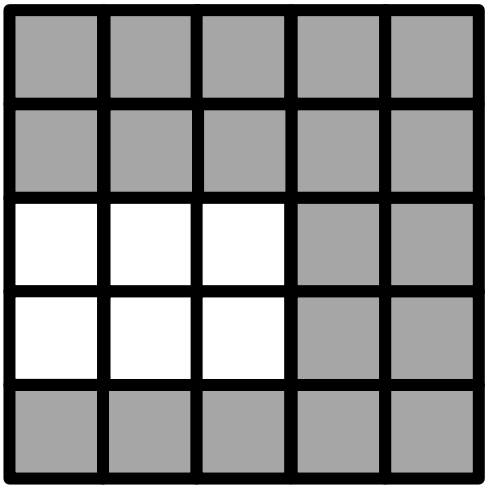

5 6 7

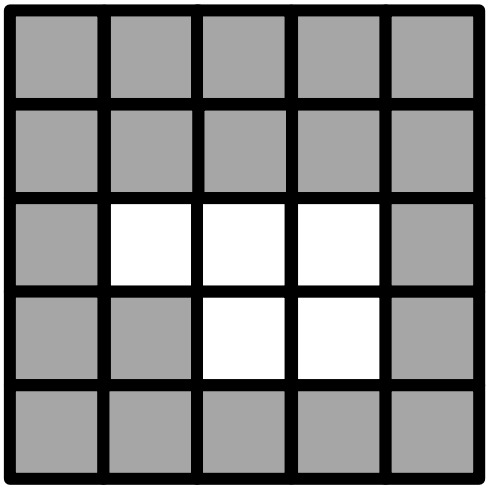

5 6 7

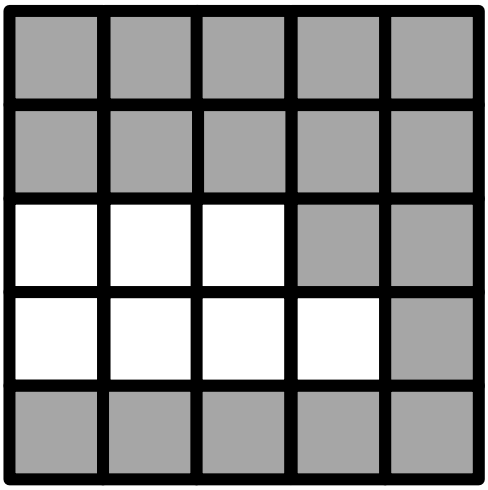

5 6 7

Copyright © 2016 Kuske Math, Inc.